08 D Type Flip Flop Test

Your Name:

1.

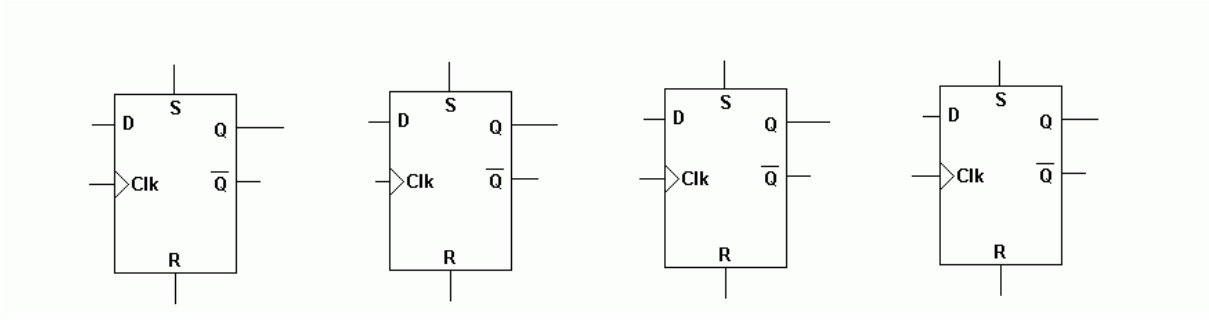

Add to the flip flops below to make the circuit diagram of a four bit binary up counter.

   Add one AND gate and connect this to make a modulo 10 counter.

   Label the clock input and the four outputs.

[7 Marks]

2.

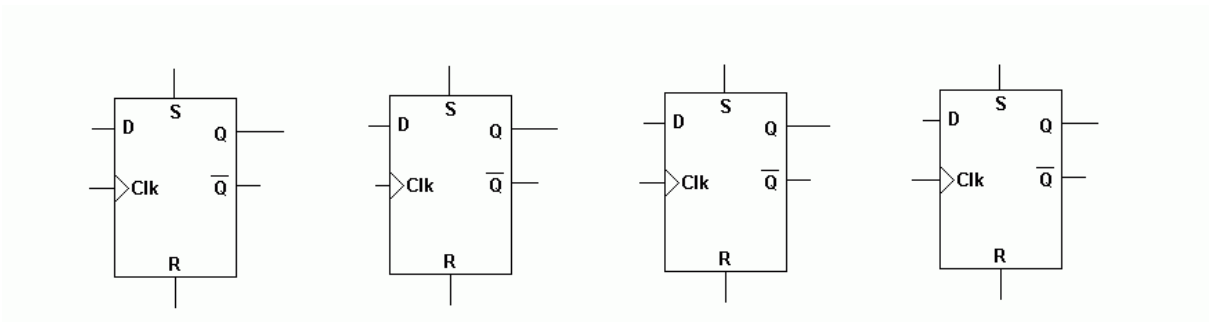

Add to the flip flops below to make the circuit diagram of a four bit shift register.

   Label the clock input, the serial data input and the four outputs.

[5 Marks]

3.

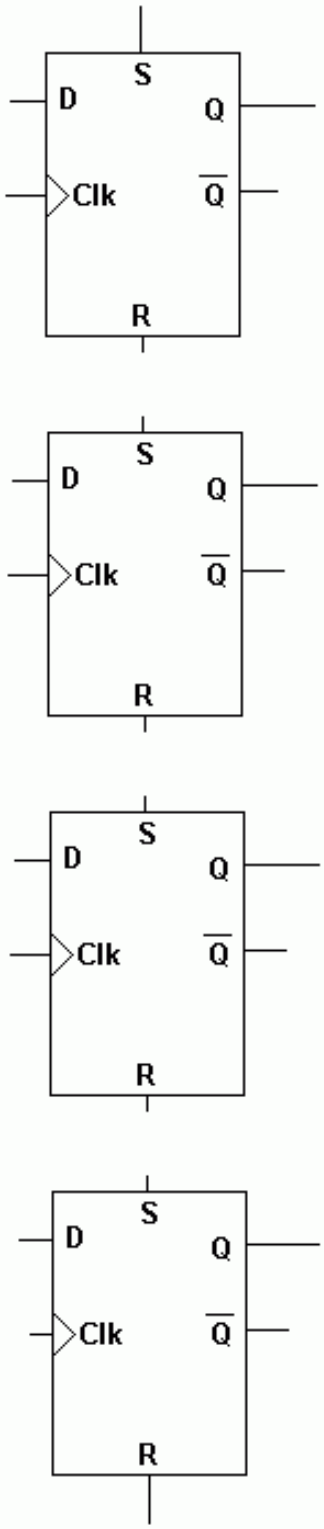

Add to the flip flops below to make the circuit diagram of a four bit data latch.

   Label the clock input, the parallel data inputs and the four outputs.

[3 Marks]

4.

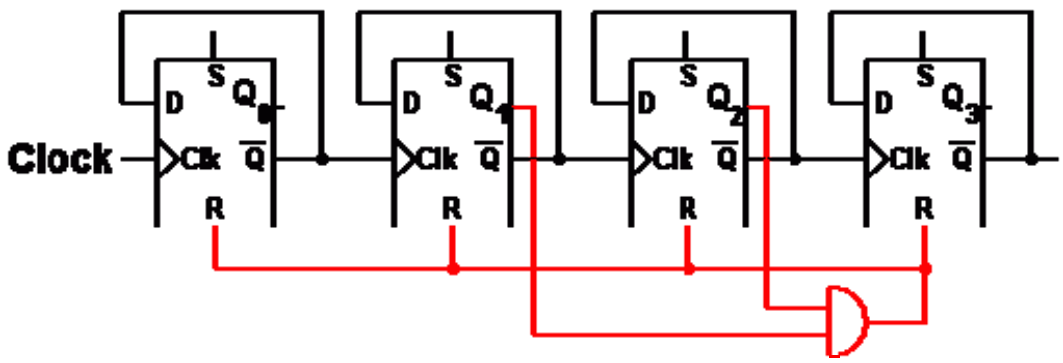

This counter will reset when it reaches _____ ?

[1 Mark]

5. The counter above is a modulo _____ counter. [1 Mark]

6. The highest number output from the counter above is a _____ . [1 Mark]

7. Draw the circuit diagram of a subsystem that divides the input frequency by two. Label the input and output. [2 Marks]